Aliens Love Underpants Addition Sheet

Write the answers in the circles.

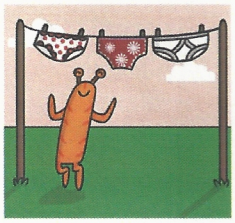

+

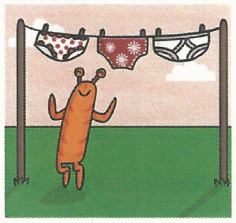

=

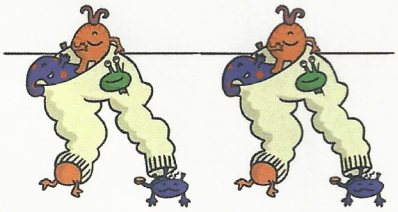

+

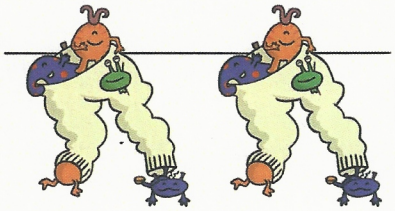

=

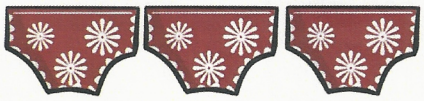

+

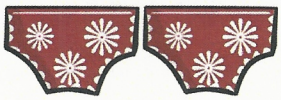

=

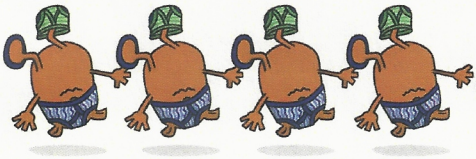

+

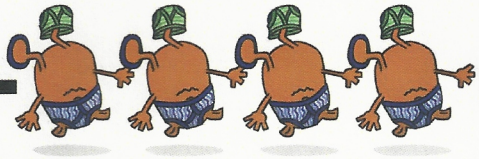

=

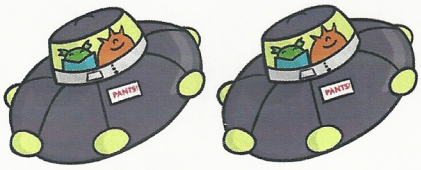

+

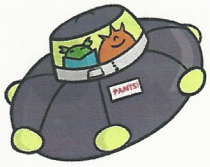

=

twinkl www.twinkl.co.uk
Copyright © Twinkl Ltd