CHALLENGE MAX!

What is the route Max needs to take?

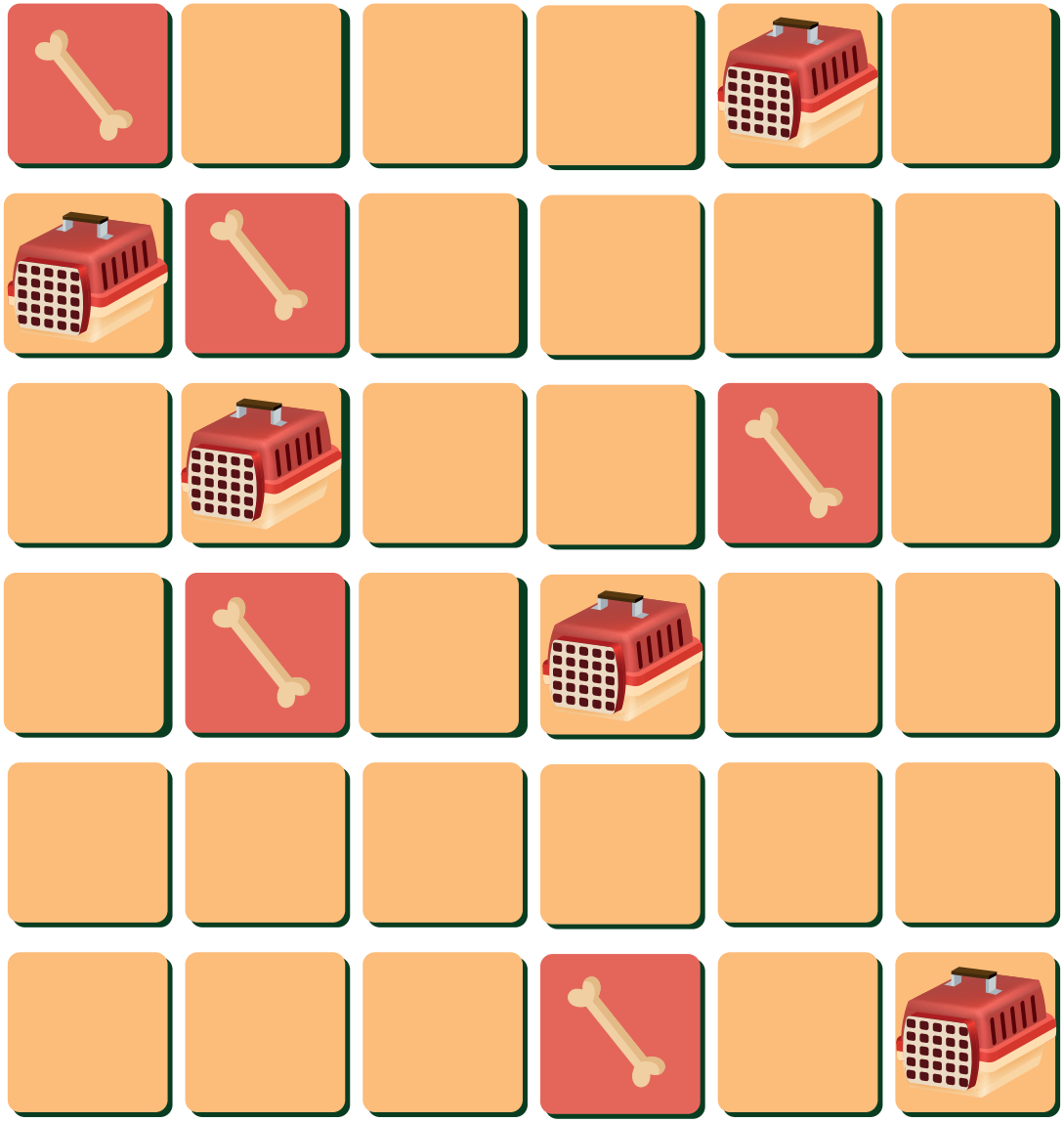

Create your own set of instructions to give to Max so he can get all five bones.

Don't let Max get caught in the cage!

The first instruction is done for you.

1. Move right, four places.

Start Here

Record your instructions on another sheet.

Teacher's Pet
www.tpet.co.uk

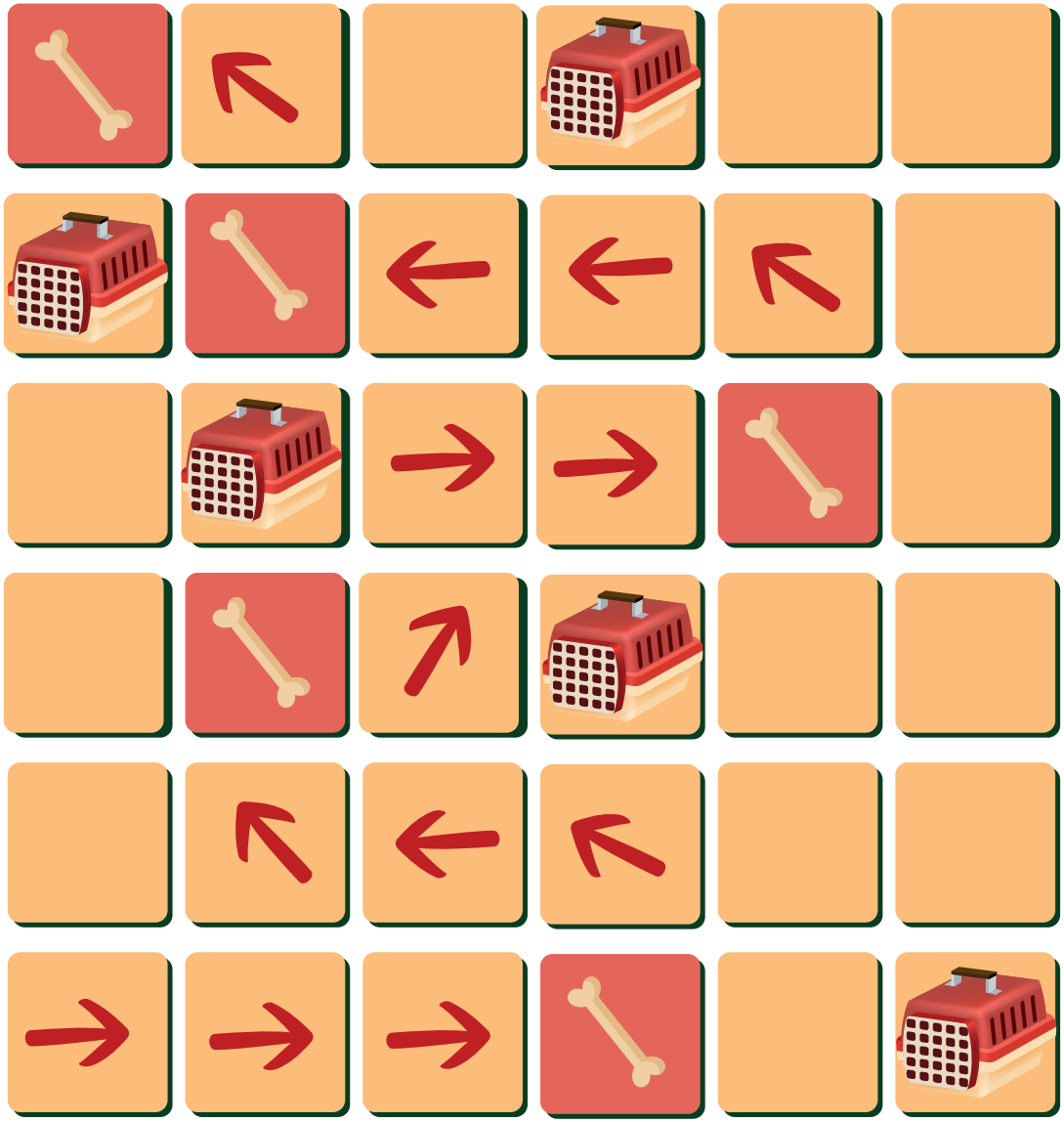

CHALLENGE MAX!

What is the route Max needs to take?

ANSWER SHEET

1. Right, Four
2. Up, One
3. Left, Two
4. Up, One
5. Right, One
6. Up, One
7. Right, Two
8. Up, One
9. Left, Three
10. Up, One
11. Left, One

www.tpet.co.uk