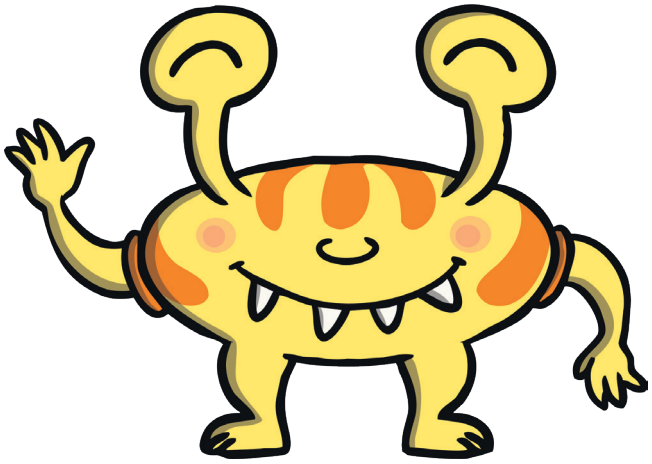

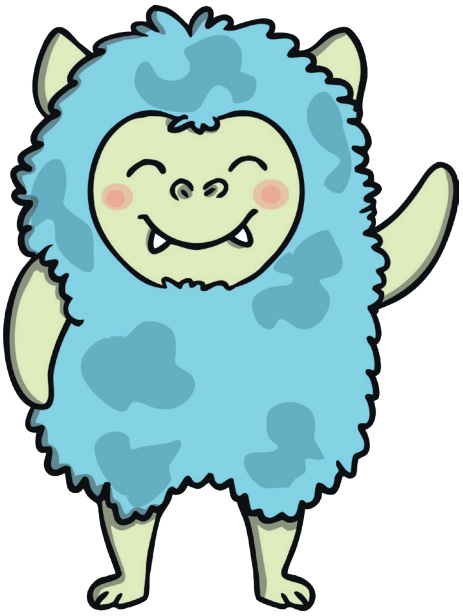

How many cubes tall is the alien?

twinkl.com

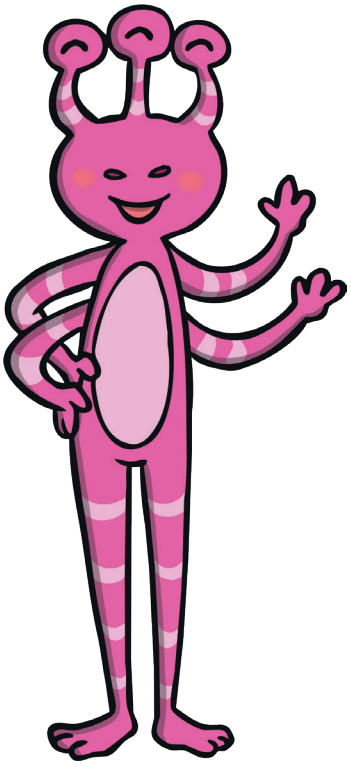

How many cubes tall is the alien?

twinkl.com

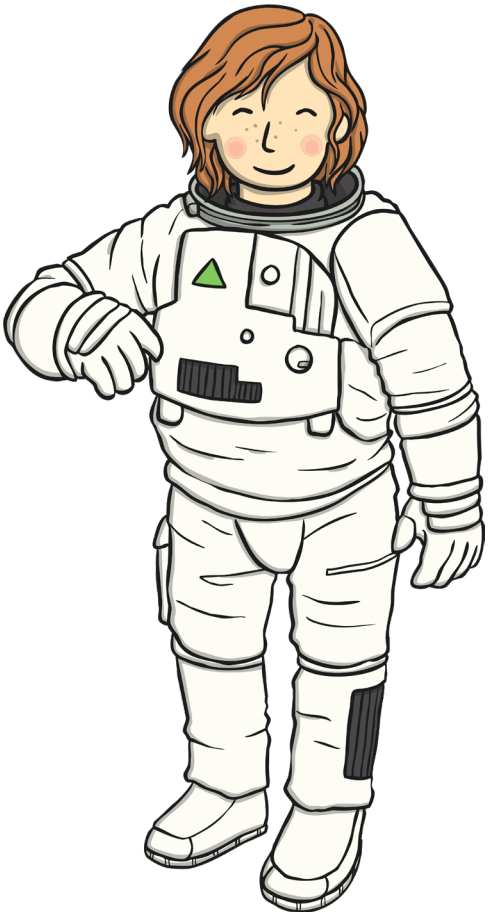

How many cubes tall is the alien?

twinkl.com

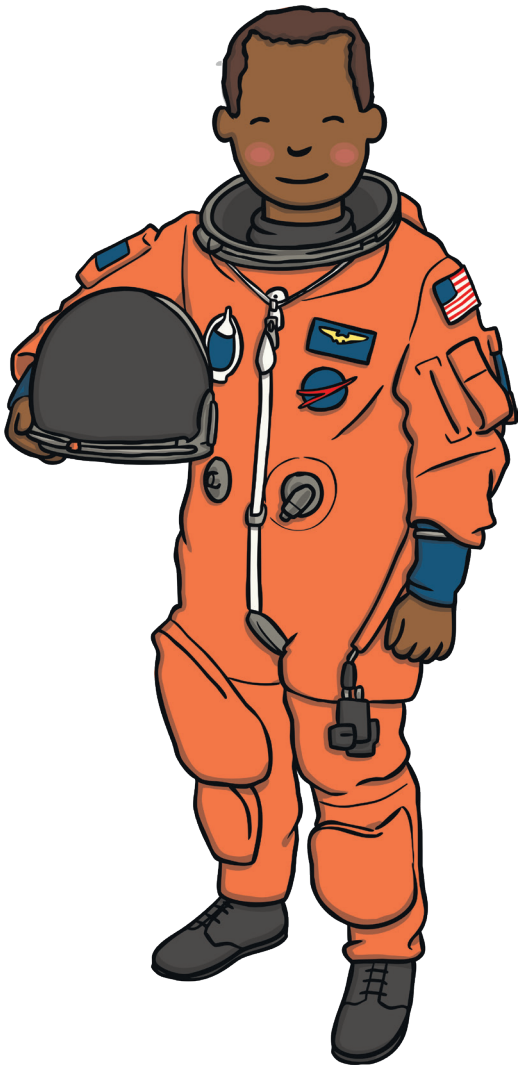

How many cubes tall is the astronaut?

twinkl.com

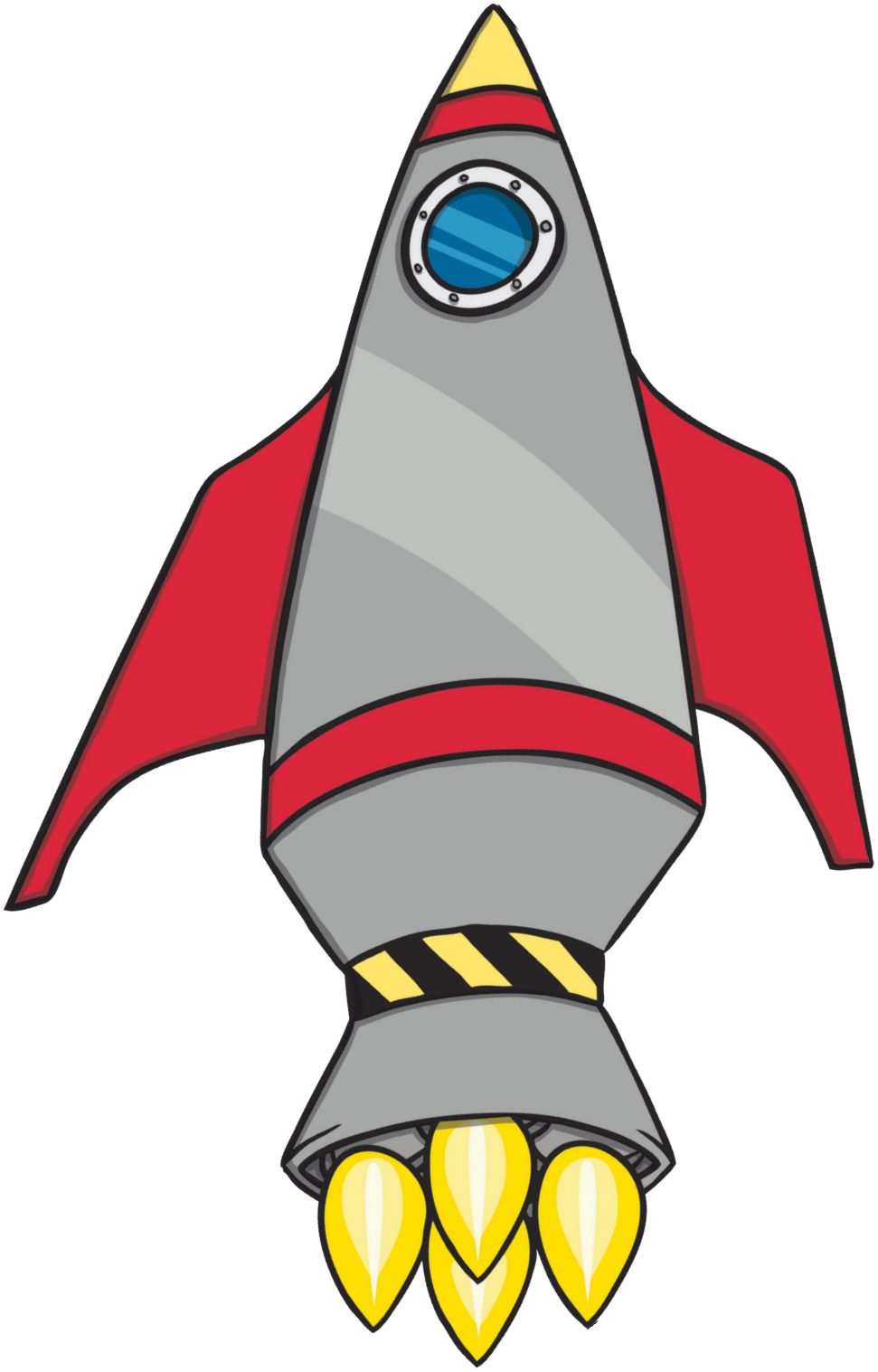

How many cubes tall is the astronaut?

twinkl.com

How many cubes tall is the rocket?

twinkl.com